Schreibe die Multiplikation unter die Würfel und berechne sie.

a) 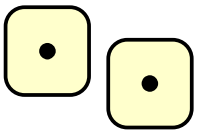

_____

b) 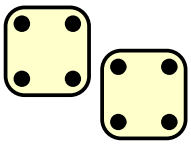

_____

c) 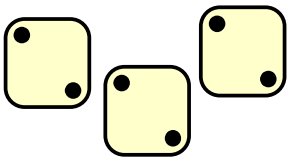

_____

d) 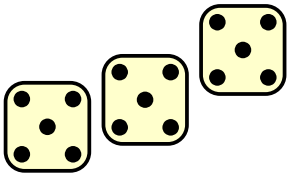

_____

e) 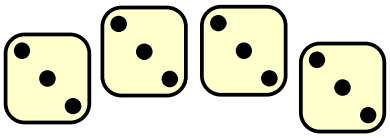

_____

f) 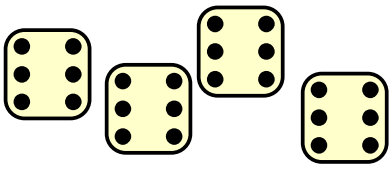

_____

g) 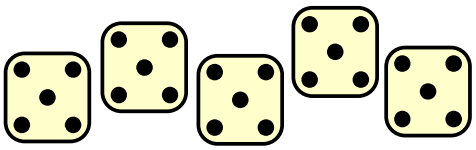

_____

© mathetreff-online.de, 05.10.2016
Unsere Nutzungsbedingungen gelten bei Verwendung dieses Dokumentes.

h)

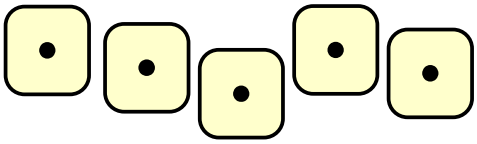

i)

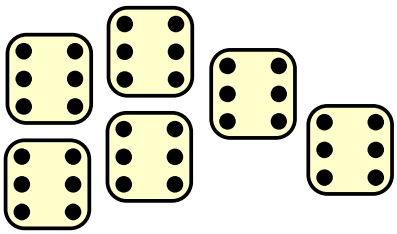

j)

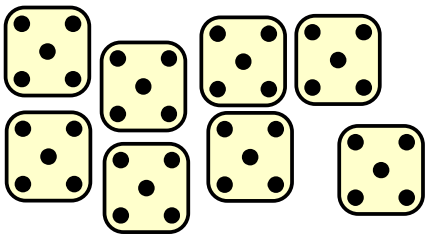

k)

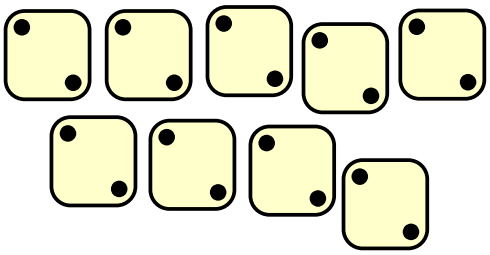

l)

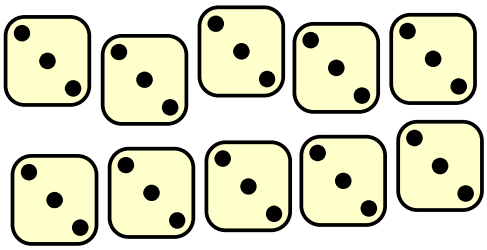

© mathetreff-online.de, 05.10.2016
Unsere Nutzungsbedingungen gelten bei Verwendung dieses Dokumentes.